Name: _____ **Grade 2**

Maths

Topic: Shapes

1. I match.

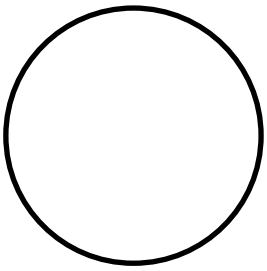

rectangle

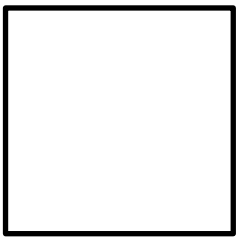

circle

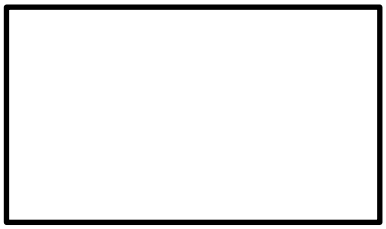

triangle

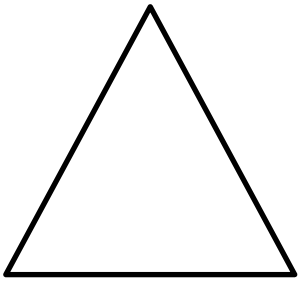

square

2.

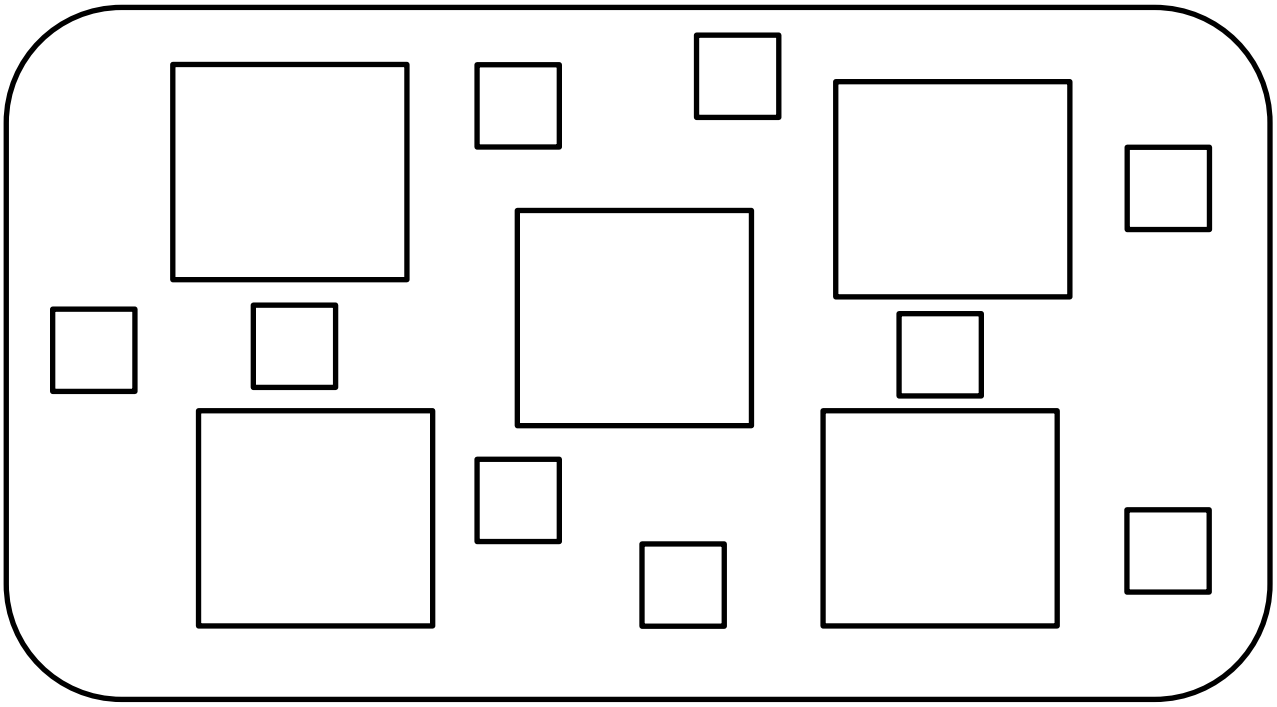

I tick [✓] the smaller squares.

3.

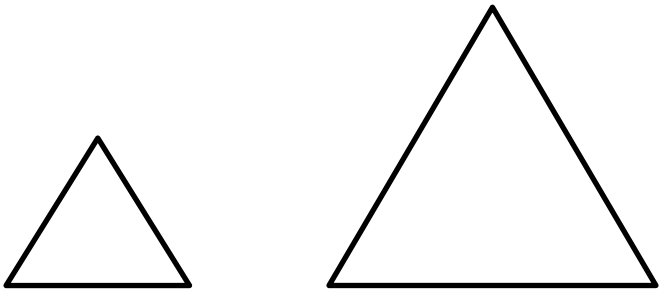

I colour the bigger triangle green.

4.

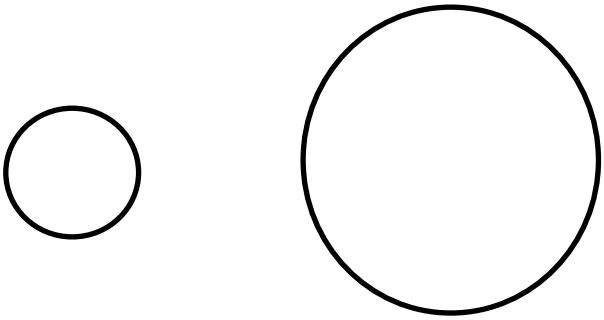

I colour the smaller circle blue.

5.

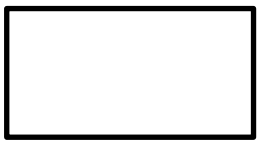

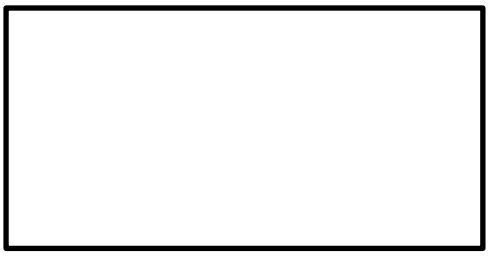

I trace the words.

smaller

bigger

6.

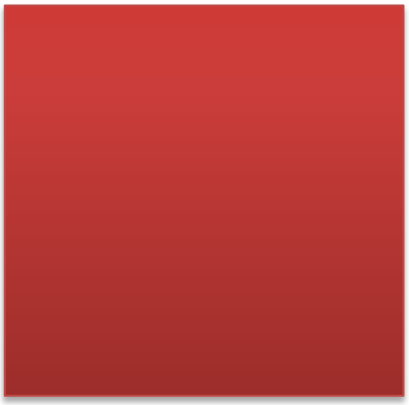

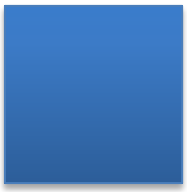

Look at the shapes carefully and write the correct word.

a) The red square is _____. (smaller, bigger)

b) The blue square is _____. (smaller, bigger)